Make the same amount

1

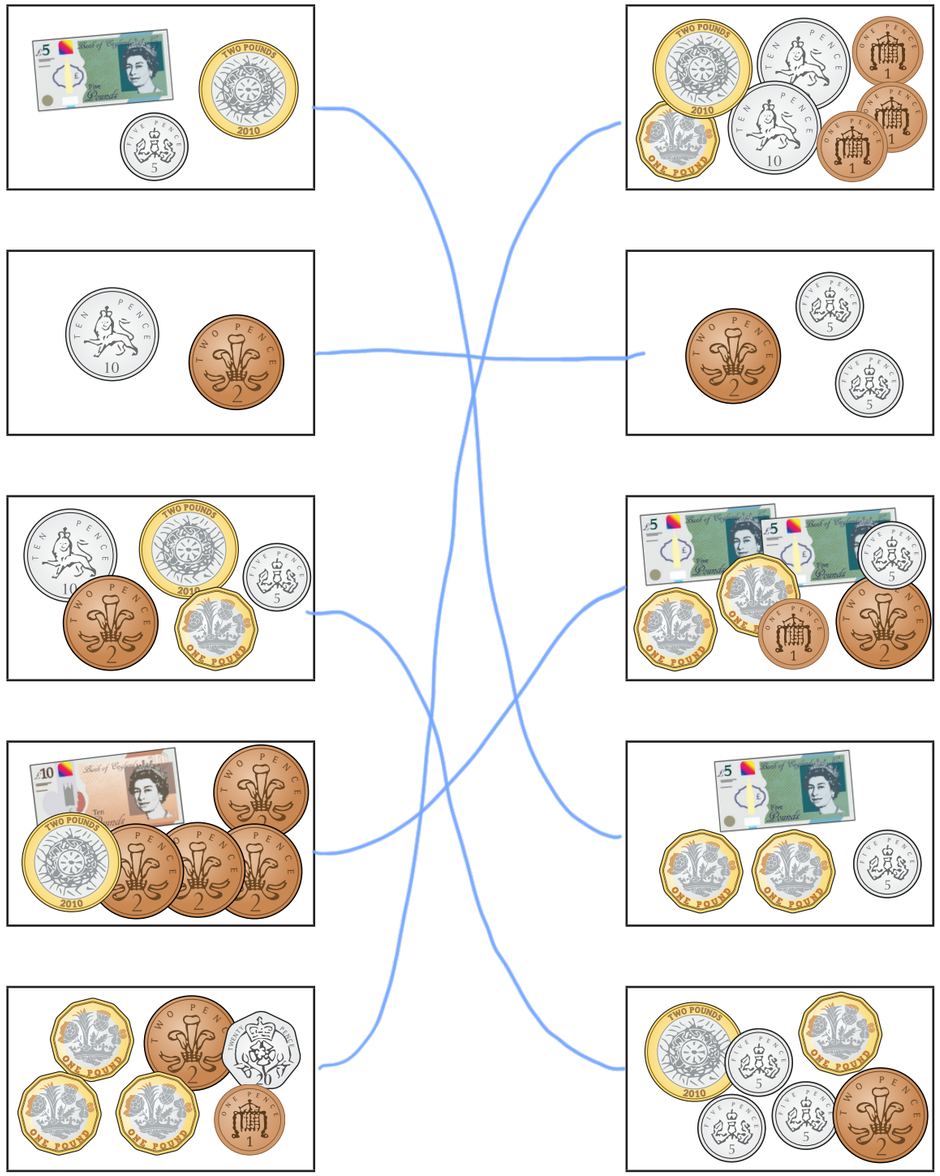

Match the amounts.

2 Rosie is making 70p in different ways.

a)

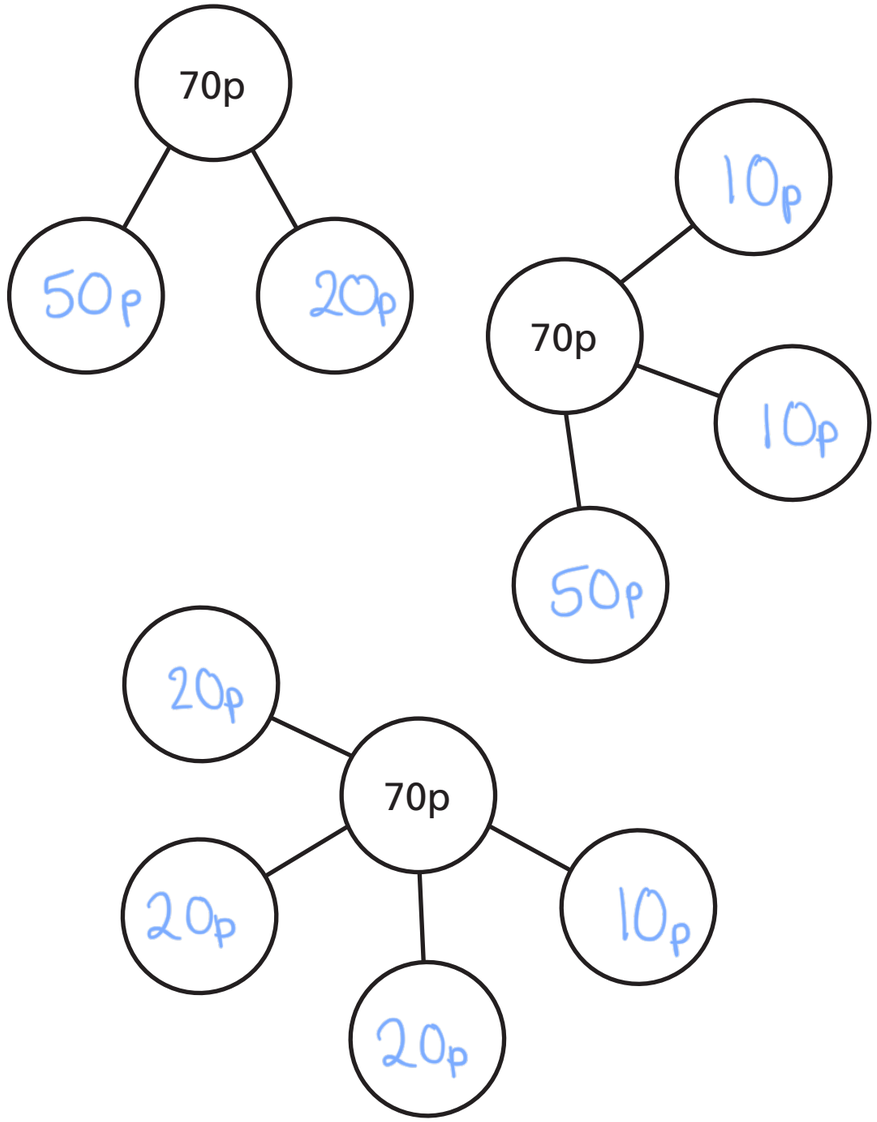

Complete the part-whole models to show the coins Rosie can use.

b) Can you make 70p in any other ways?

Talk about it with a partner.

© White Rose Maths 2019

3

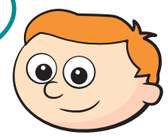

I have £30 in notes.

a) What notes could Ron have?

£20 £10

b) What is the fewest number of notes Ron could have? 2

Which notes are they?

£20 £10

c) What is the greatest number of notes Ron could have? 6

Which notes are they?

£5 x 6

4

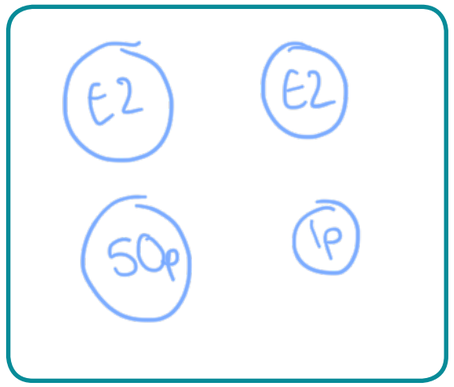

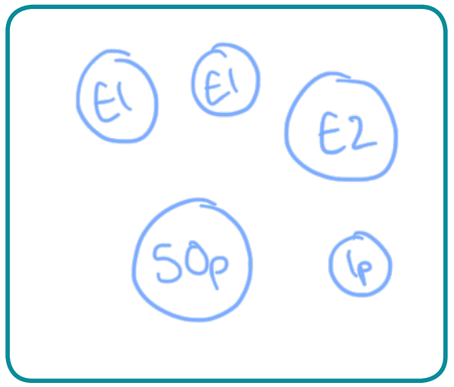

Represent £4 and 51p in two different ways.

5 Dexter, Dora and Rosie each have some money.

a)

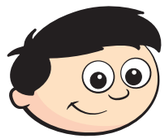

I have two 20p coins and four 10p coins.

How much money does Dexter have? 80p

b)

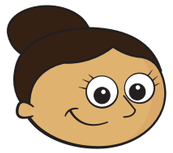

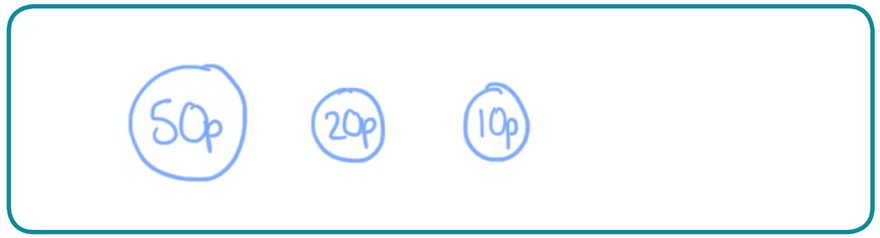

I have the same amount of money as Dexter, but only three coins.

Draw Dora's coins.

c)

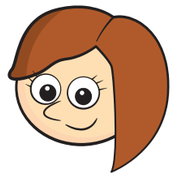

I have the same coins as Dora and I have two notes.

How much money could Rosie have?

£ 20 and 80 p

Compare answers with a partner.

© White Rose Maths 2019